INDIAN SCHOOL DARSAIT
SCIENTIFIC SKILL – EVALUATION II
NOVEMBER 2016
ENVIRONMENTAL STUDIES

Grade: III Div: …. Date:……..

Name:…….. G: …… Roll No:……

I Circle the odd ones.

1.	Bank	Post office	Garden	Fire station
2.	Painter	Carpenter	Architect	Tailor
3.	Potter's wheel	Clay	Trowel	Steel
4.	Florist	Dancer	Musician	Clown

II Identify the people from the work they do.

1. 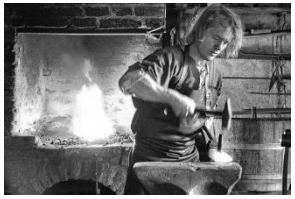 _____

2. 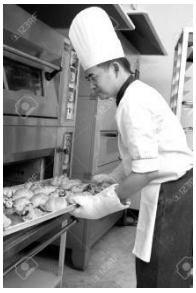 _____

3. 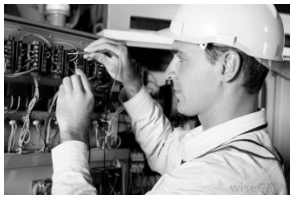 _____

4. 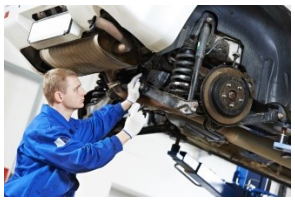 _____

5. 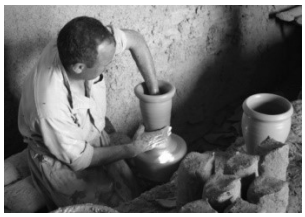 _____

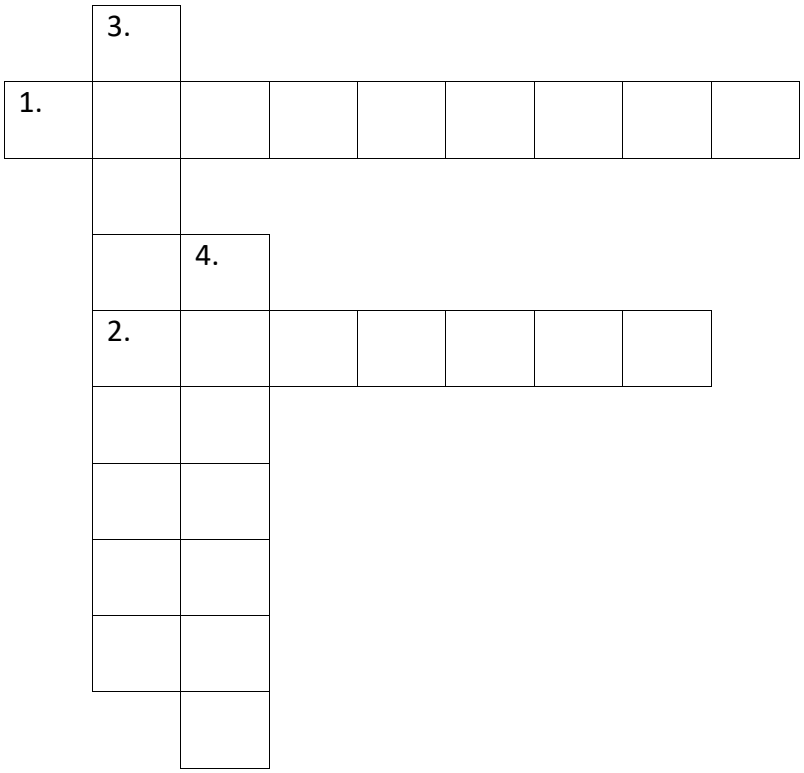

III Solve the crossword puzzle.

Across:

1. We keep this along with our money in a bank.
2. He mends our shoes and sandals.

Down:

3. A chemist sells this.
4. The art of making earthern pots.

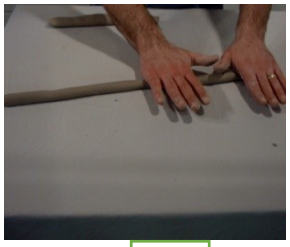

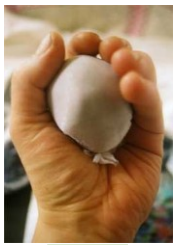

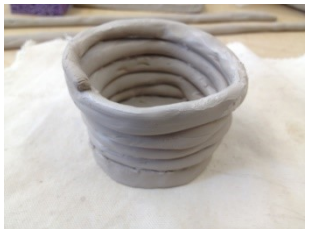

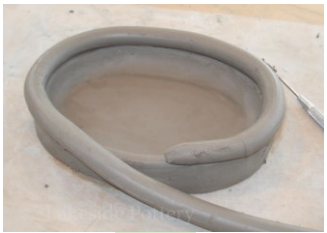

IV The different steps in making a bowl from a coil of clay is given in an incorrect order. Write the correct number in the boxes given below each step.

V Write any two household work you do at home to help your elders.

_____

_____

_____

ISD/EVS/III/Sc.Skill/2016-17