INDIAN SCHOOL DARSAIT
TERM I – SEPTEMBER 2017
HALF YEARLY EXAMINATION
ENVIRONMENTAL STUDIES

Class: I Sec: Max.Marks: 25
Date: 17.9.2017 Time: 1 hr.
Name: …….. Roll No: ……

I. Fill in the blanks with the words given below. 4 x 1 = 4

( energy, friends, skin, trees )

1. Plants are our green _____ .
2. We feel things with our _____.
3. Big and strong plants are called _____.
4. We get _____ from food.

II. Identify the below pictures and fill the missing letters. 4 x 1 = 4

| | | | |
|---|---|---|---|
| 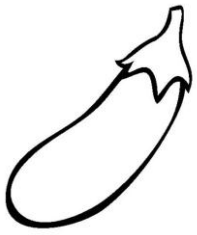 | 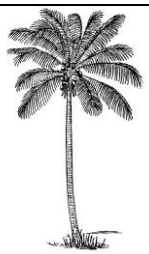 | 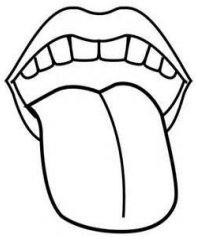 | 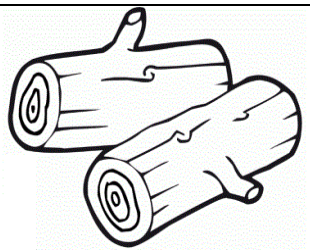 |
| B R _ _ J A L | C O C _ N _ T | T _ N _ U E | W _ _ D |

III. Circle the odd one in each group. 4 x ½ = 2

1. meat egg apple
2. ear leg skin
3. wheat rice fish
4. mango rose banyan

IV. Match the following. 4 x ½ = 2

1 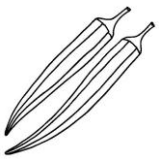 eyes

2 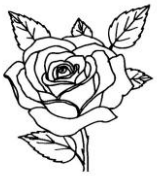 vegetable

3 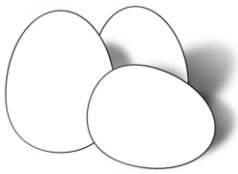 shrub

4 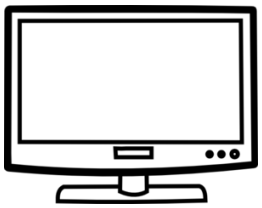 animal

V. Tick ( ✓ ) the correct answers. 4 x ½ = 2

1. The meal that we take in the afternoon is called?

(a) lunch ☐ (b) dinner ☐ (c) breakfast ☐

2. We get _____ from plants.

a) eggs ☐ (b) pulses ☐ (c) milk ☐

3. We make butter from _____.

a) milk ☐ (b) fruits ☐ (c) vegetables ☐

4. The wheat plant is a _____.

a) shrub ☐ (b) tree ☐ (c) herb ☐

VI. Put this plant products in the correct columns. 6 x ½ = 3

| apple | wheat | potato | cauliflower | maize | grapes |
|---|---|---|---|---|---|

| Vegetables | Fruits | Cereals |
|---|---|---|
| 1. | 1. | 1. |
| 2. | 2. | 2. |

VII. Answer the following. 2 x 2 = 4

1. Why do we need food? Write any two points.

_____

_____

_____

2. Why do we call plants as our green friends?

_____

_____

_____

VIII.

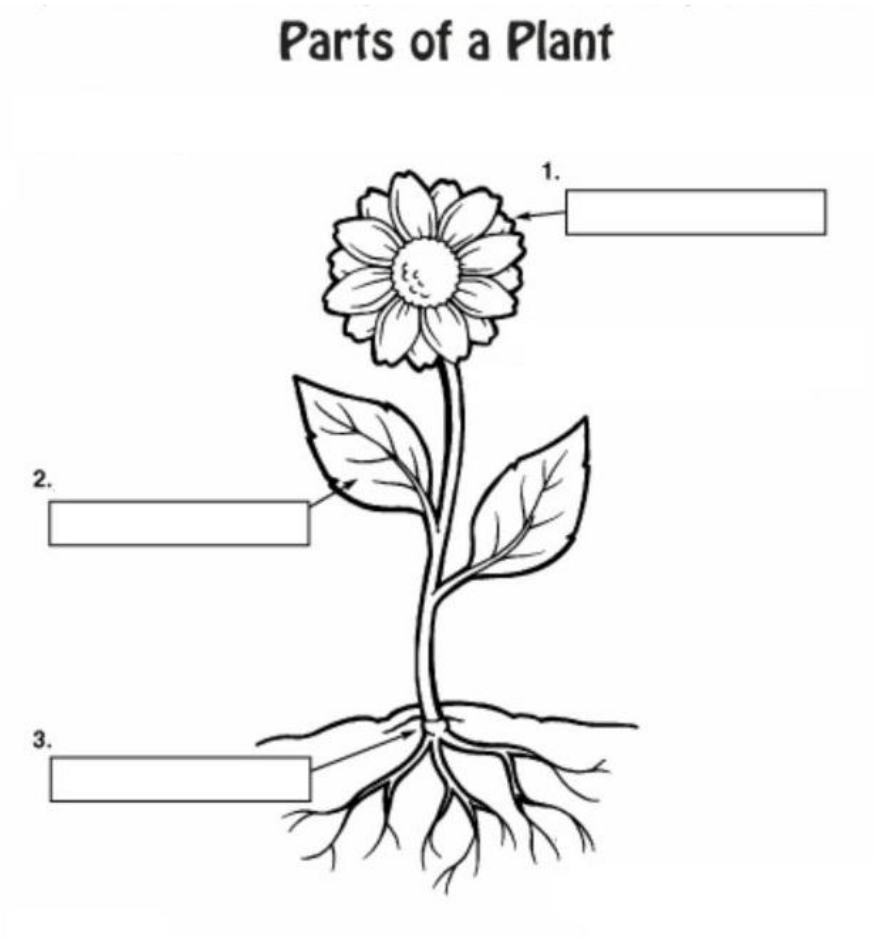

Label the parts of plant and colour it. 4 x 1 = 4