INDIAN SCHOOL DARSAIT
MATHEMATICS
REVISION (0 – 70)

CLASS:KG II SEC:..... DATE:.....

NAME:.....

Write numbers 0-70

Ring the bigger number.

18	25
31	41
49	50

Write the number between.

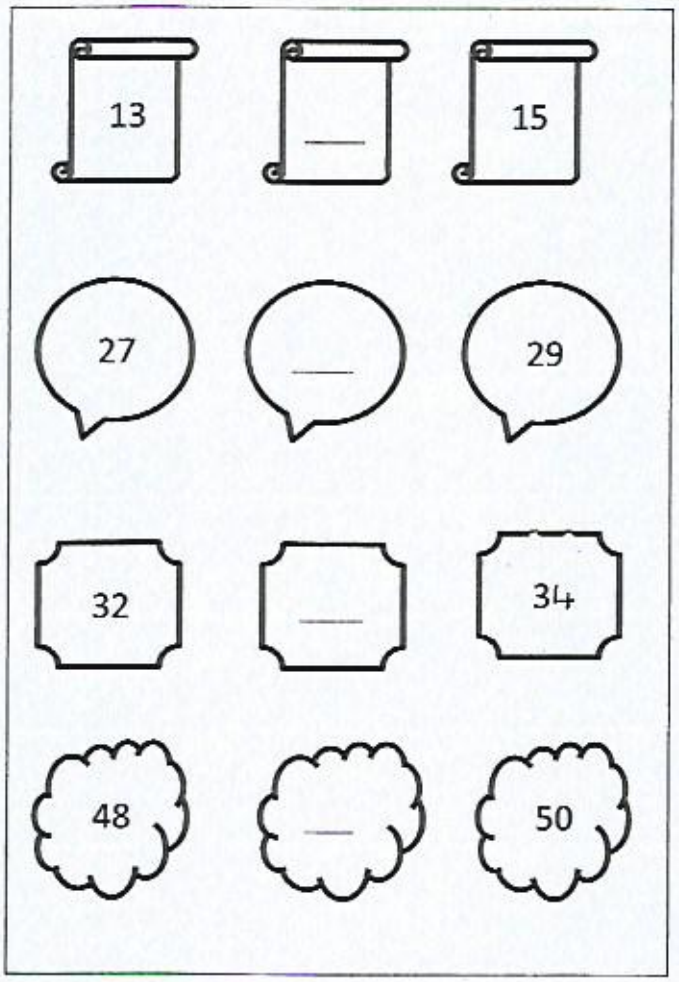

Write the number that come after.

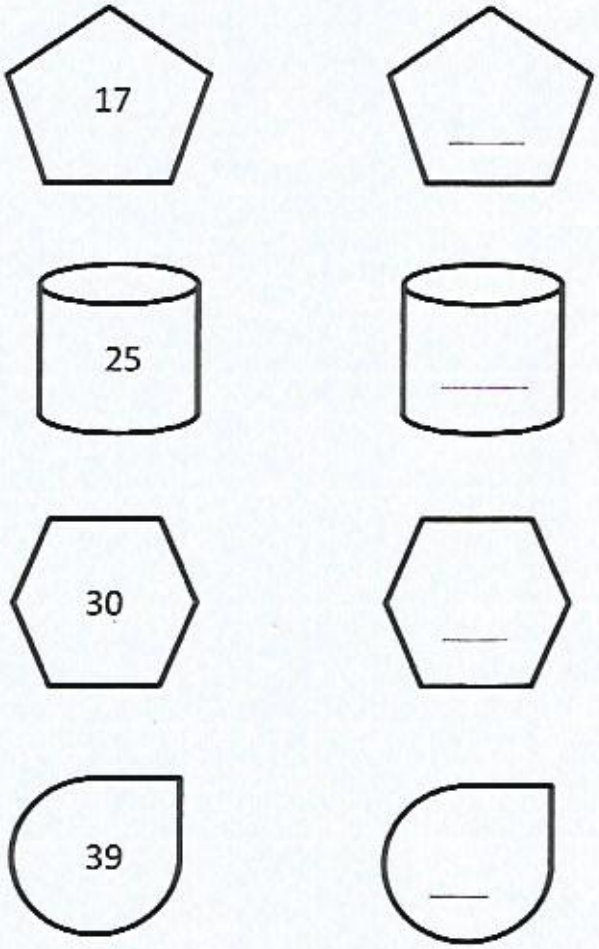

Write the missing numbers.

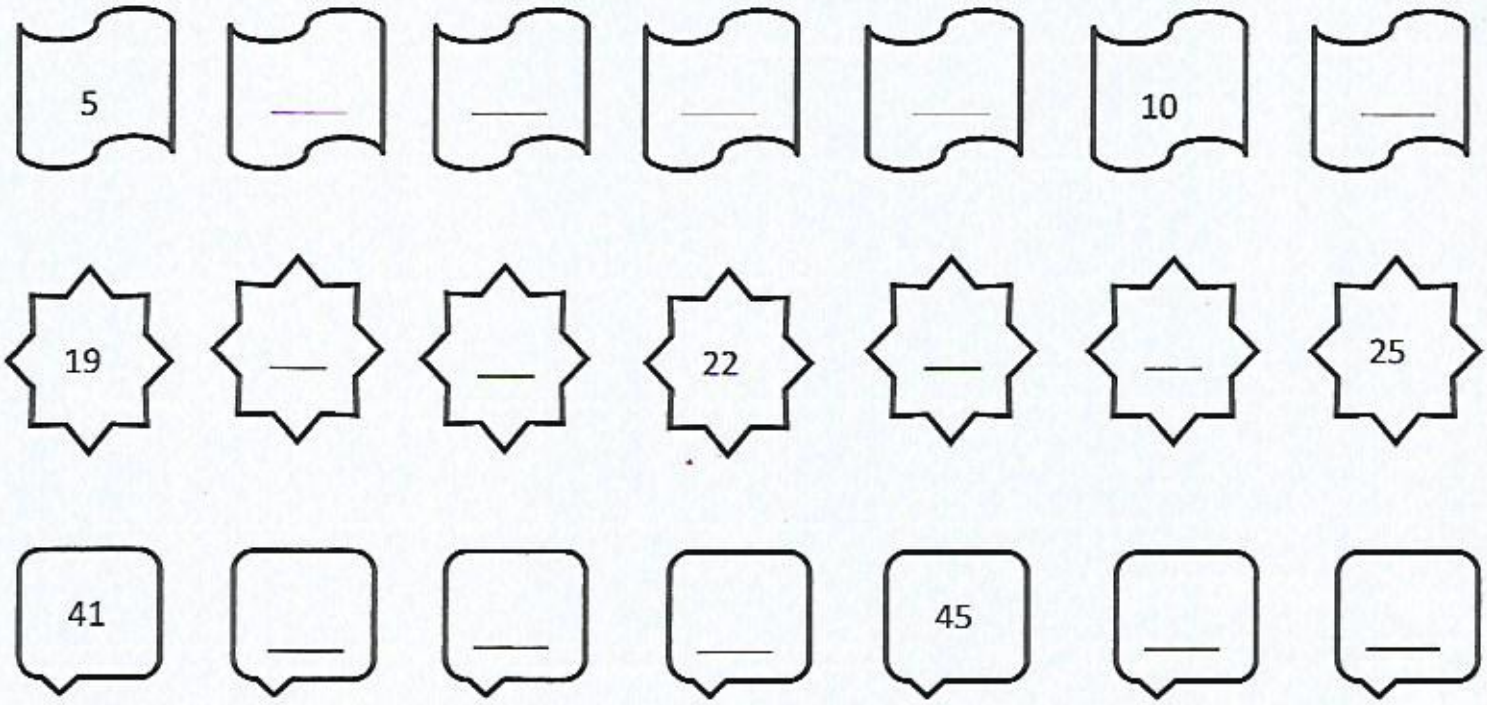