INDIAN SCHOOL DARSAIT
2018-19
Revision Worksheet – Maths
Shapes and Patterns & Addition up to 10

Name: …….. Date : ……

Class I & Sec: …….. Roll No : …….

QI. Guess my shape and draw it.

I have 4 sides. All the sides are equal.	I have 3 sides and 3 corners.	I have 0 sides and 0 corners.

QII. Cut and paste the objects that match the solid shapes.

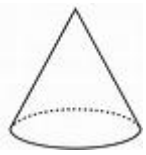	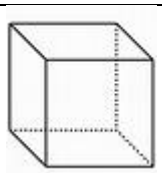	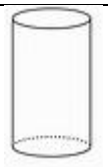	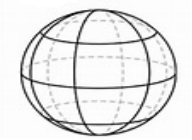

QIII. Look at the pattern and colour the shape that comes next.

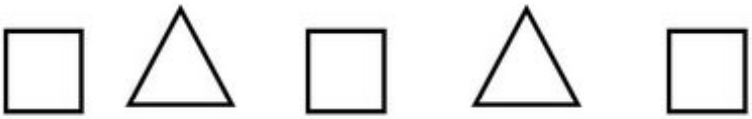	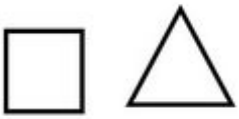
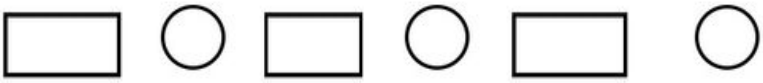	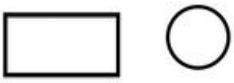

QIV.

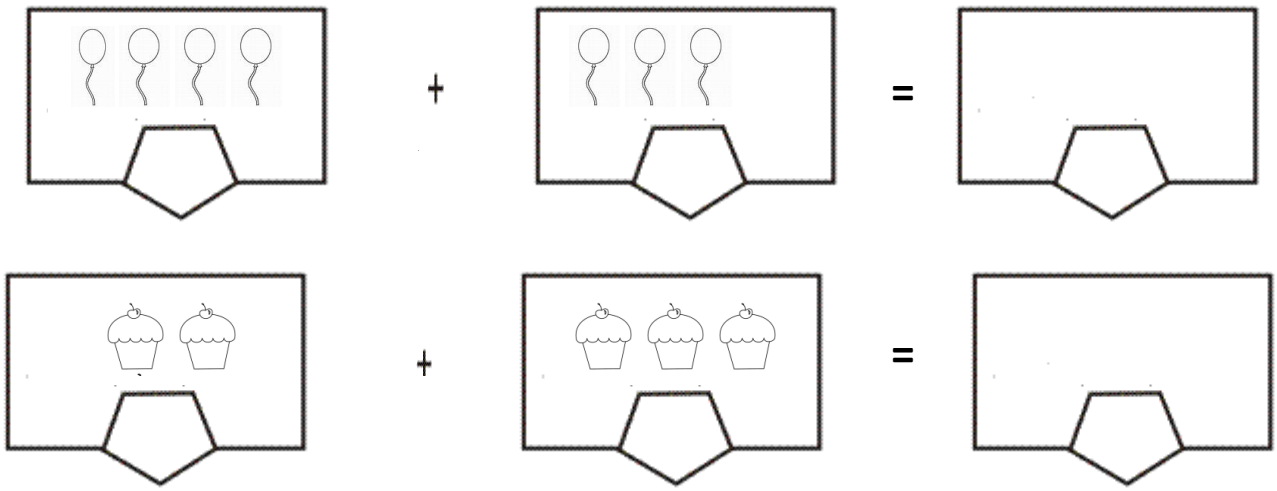

Count and add

Q V. Add

	O
	5
+	3

	O
	6
+	0

	O
	2
+	2

Q VII. Solve

Ben has 3 hats.

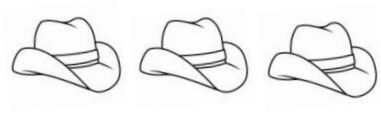

Jill has 2 hats

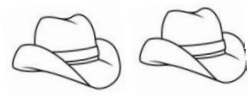

How many hats do they have all together?

Answer : _____ + _____ = _____ hats.