INDIAN SCHOOL DARSAIT
MATHEMATICS
DIVISION READINESS
PRACTICE WORKSHEET

STD : II SEC : …… Date :……..

Name:…….. Roll No:……

I) Share equally to find how many for each:

a) 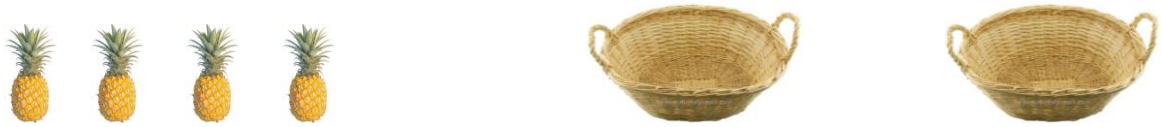

_____ pineapples in each basket.

b) 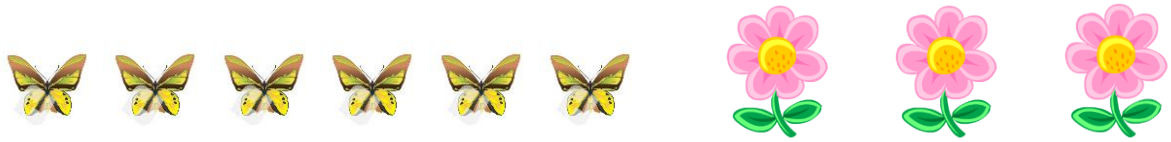

_____ butterflies on each flower.

c) 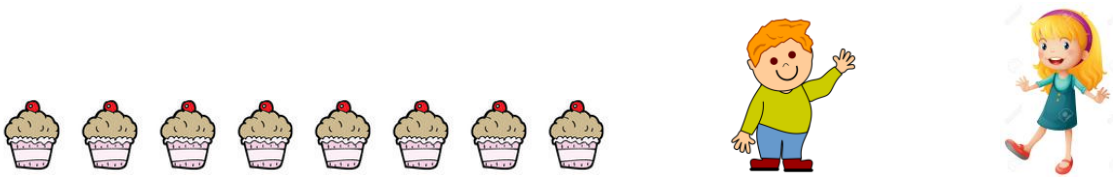

Each child gets _____ pastries.

d) 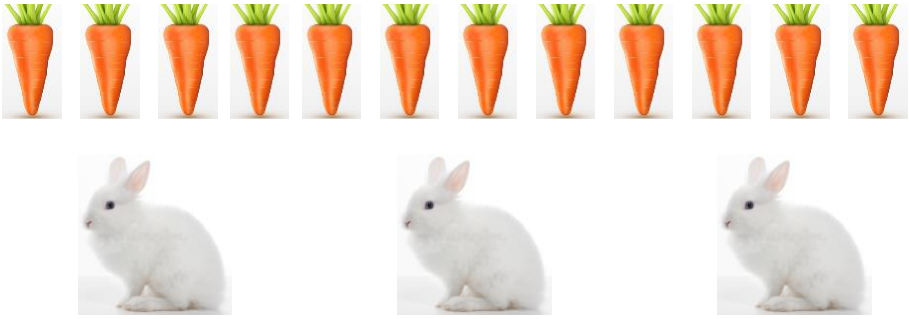

_____ carrots for each rabbit.

ISD/MS/MATH/II/PWS/2017-18

II) Put into groups to find the number of groups:

a) 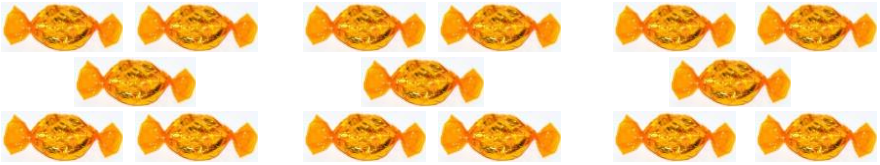

15 toffees put into groups of 5 gives _____ groups.

b) 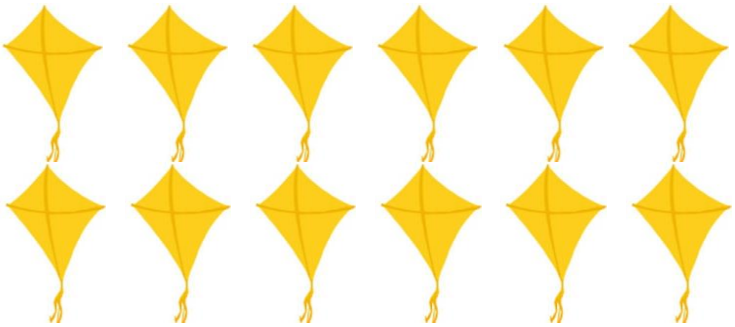

12 kites put into groups of 3 gives _____ groups.

c) 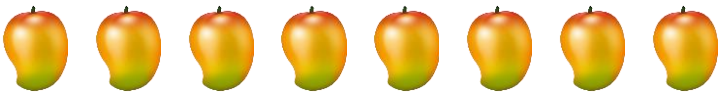

8 mangoes put into groups of 4 gives _____ groups.

d) 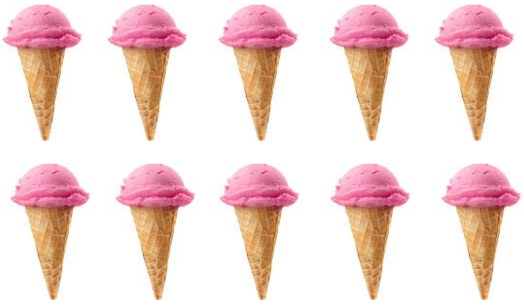

10 ice-creams put into groups of 2 gives _____ groups.